Growth Chart

4th Grade - Readiness Standard 6 - 3.NF.2

Name_____ Date_____

Learning Target: I will name fractions on a number line.

Goal: 5 out of 6 correct

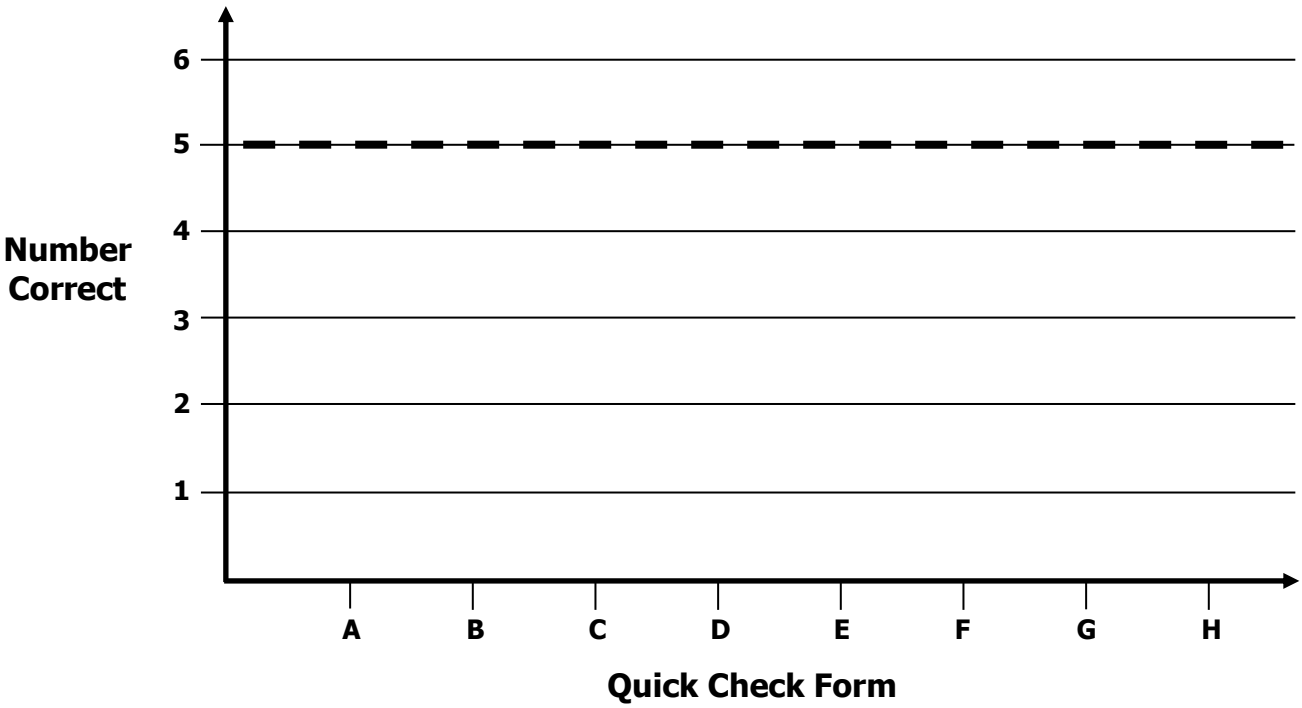

Intervention	Date	Score
Session 1:		
Session 2:		
Session 3:		
Session 4:		
Session 5:		
Session 6:		
Session 7:		
Session 8:		

© OAISD, November 2018

Quick Check - Form A

4th Grade - Readiness Standard 6 - 3.NF.2

Name_____ Date_____

Learning Target: I will name fractions on a number line.
(Work time: 4 minutes)

Problems 1-2: Write the name of each equal part between 0 and 1.

1.

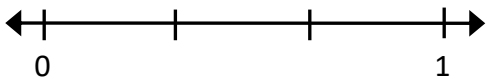

_____

2.

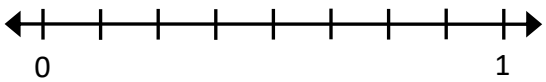

_____

Problems 3-6: Write the name of each fraction.

3.

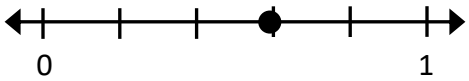

_____

4.

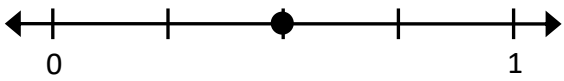

_____

5.

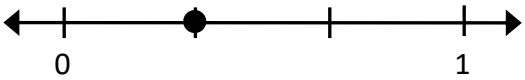

_____

6.

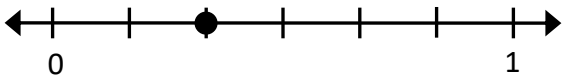

_____

© OAISD, November 2018

Quick Check - Form B

4th Grade - Readiness Standard 6 - 3.NF.2

Name_____ Date_____

Learning Target: I will name fractions on a number line.
(Work time: 4 minutes)

Problems 1-2: Write the name of each equal part between 0 and 1.

1.

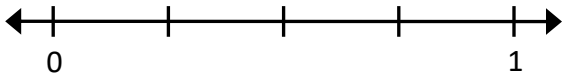

_____

2.

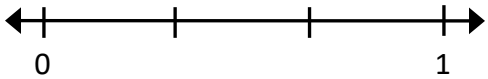

_____

Problems 3-6: Write the name of each fraction.

3.

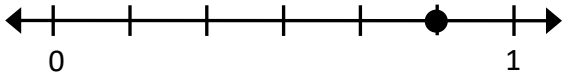

_____

4.

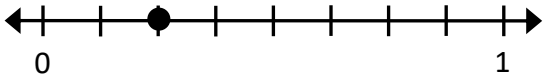

_____

5.

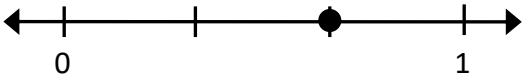

_____

6.

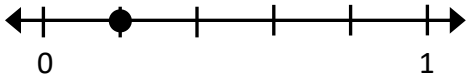

_____

© OAISD, November 2018

Quick Check - Form C

4th Grade - Readiness Standard 6 - 3.NF.2

Name_____ Date_____

Learning Target: I will name fractions on a number line.
(Work time: 4 minutes)

Problems 1-2: Write the name of each equal part between 0 and 1.

1.

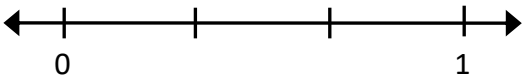

_____

2.

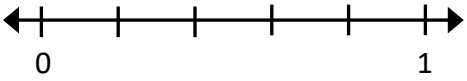

_____

Problems 3-6: Write the name of each fraction.

3.

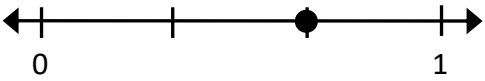

_____

4.

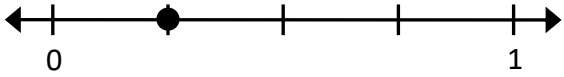

_____

5.

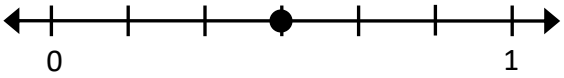

_____

6.

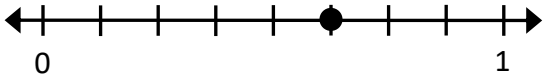

_____

© OAISD, November 2018

Quick Check - Form D

4th Grade - Readiness Standard 6 - 3.NF.2

Name_____ Date_____

Learning Target: I will name fractions on a number line.
(Work time: 4 minutes)

Problems 1-2: Write the name of each equal part between 0 and 1.

1.

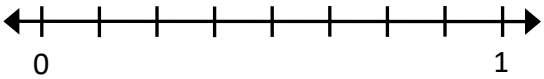

_____

2.

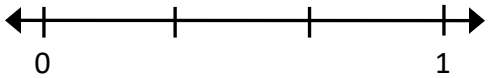

_____

Problems 3-6: Write the name of each fraction.

3.

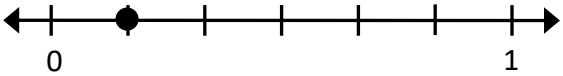

_____

4.

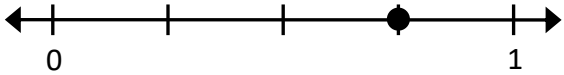

_____

5.

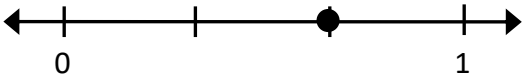

_____

6.

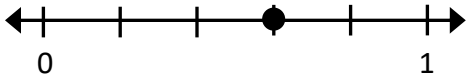

_____

© OAISD, November 2018

Quick Check - Form E

4th Grade - Readiness Standard 6 - 3.NF.2

Name_____ Date_____

Learning Target: I will name fractions on a number line.
(Work time: 4 minutes)

Problems 1-2: Write the name of each equal part between 0 and 1.

1.

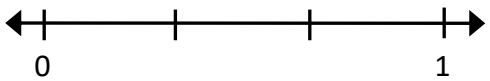

_____

2.

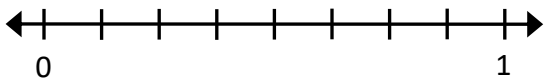

_____

Problems 3-6: Write the name of each fraction.

3.

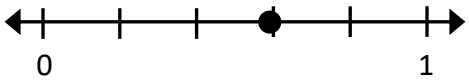

_____

4.

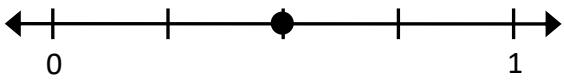

_____

5.

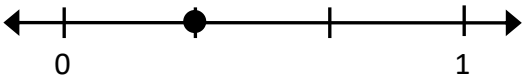

_____

6.

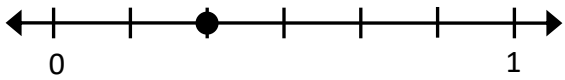

_____

© OAISD, November 2018

Quick Check - Form F

4th Grade - Readiness Standard 6 - 3.NF.2

Name_____ Date_____

Learning Target: I will name fractions on a number line.
(Work time: 4 minutes)

Problems 1-2: Write the name of each equal part between 0 and 1.

1.

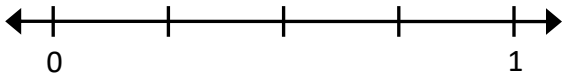

_____

2.

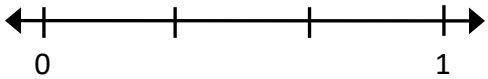

_____

Problems 3-6: Write the name of each fraction.

3.

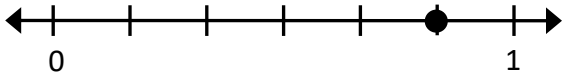

_____

4.

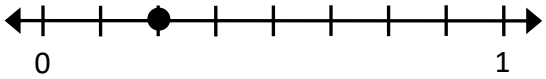

_____

5.

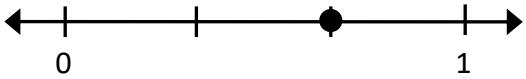

_____

6.

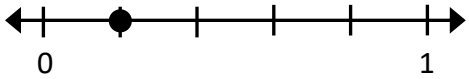

_____

© OAISD, November 2018

Quick Check - Form G

4th Grade - Readiness Standard 6 - 3.NF.2

Name_____ Date_____

Learning Target: I will name fractions on a number line.
(Work time: 4 minutes)

Problems 1-2: Write the name of each equal part between 0 and 1.

1.

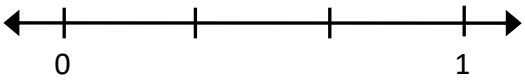

_____

2.

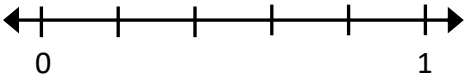

_____

Problems 3-6: Write the name of each fraction.

3.

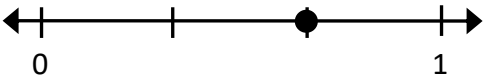

_____

4.

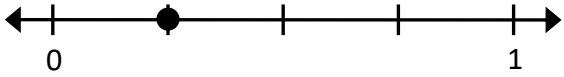

_____

5.

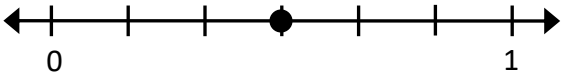

_____

6.

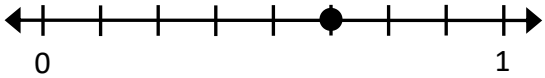

_____

© OAISD, November 2018

Quick Check - Form H

4th Grade - Readiness Standard 6 - 3.NF.2

Name_____ Date_____

Learning Target: I will name fractions on a number line.
(Work time: 4 minutes)

Problems 1-2: Write the name of each equal part between 0 and 1.

1.

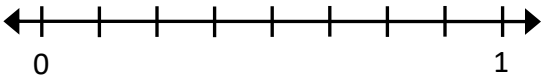

_____

2.

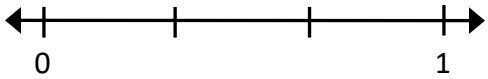

_____

Problems 3-6: Write the name of each fraction.

3.

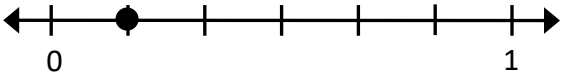

_____

4.

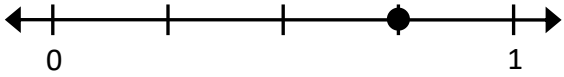

_____

5.

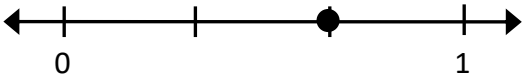

_____

6.

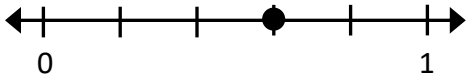

_____

© OAISD, November 2018